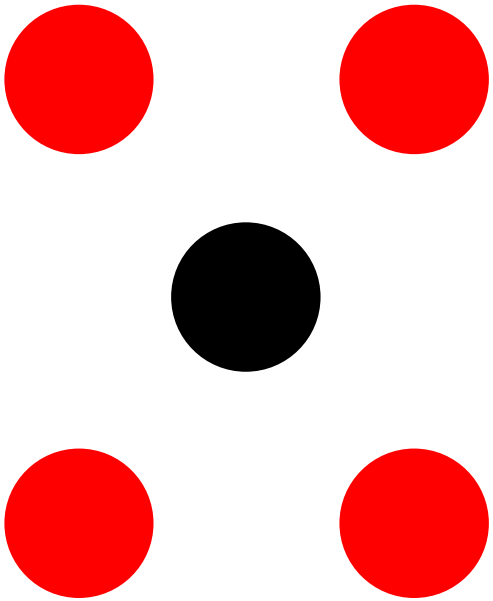

White Rose Maths

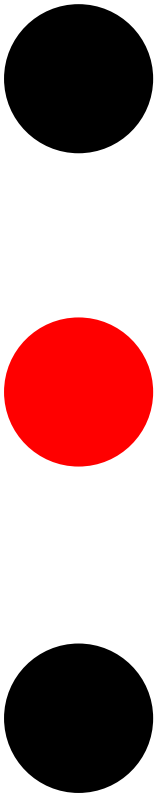

White Rose Maths

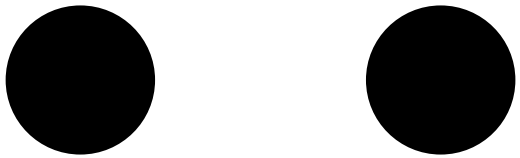

White Rose Maths

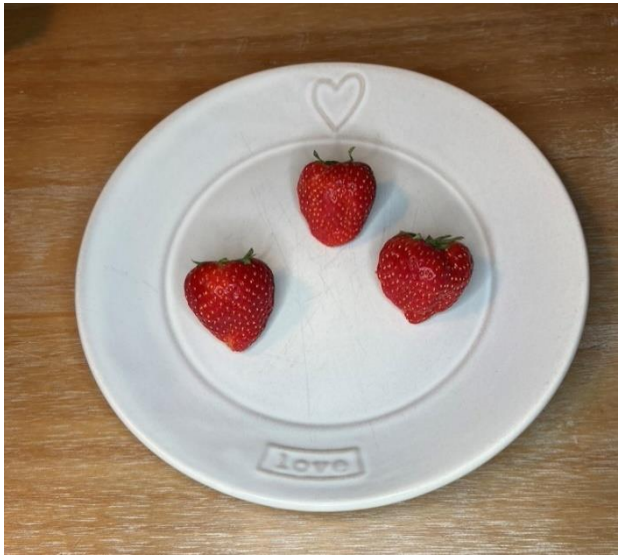

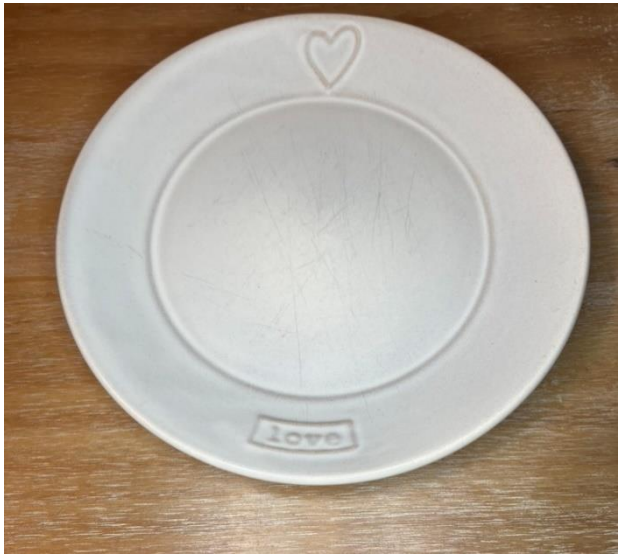

White Rose Maths

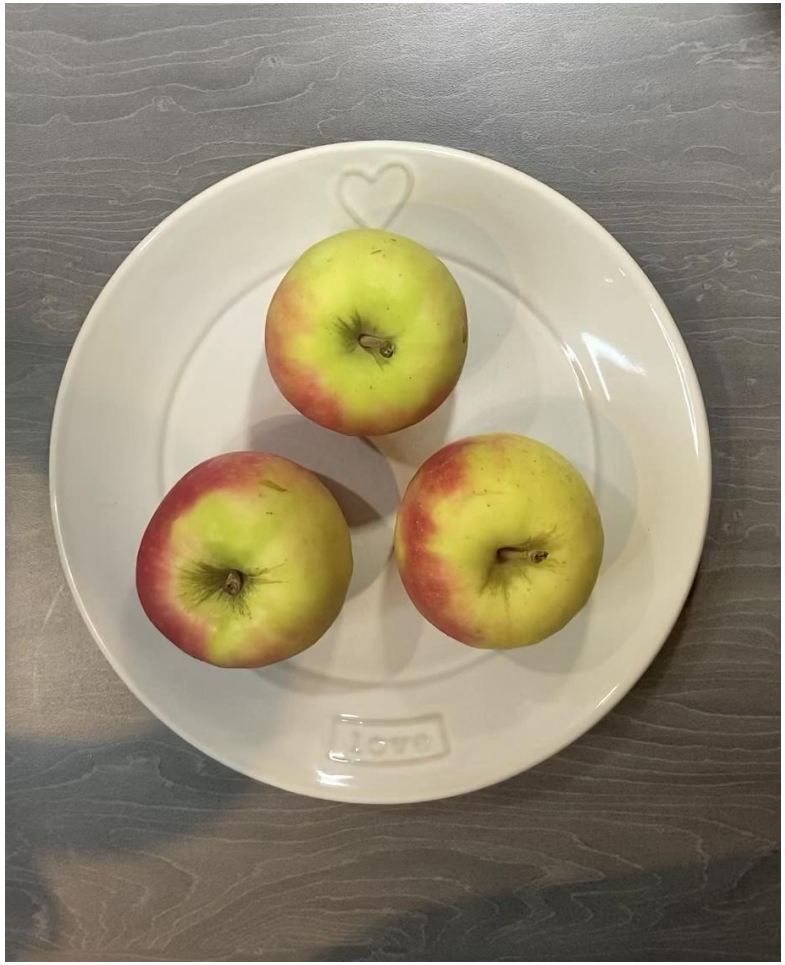

White Rose Maths

#MathsEveryoneCan

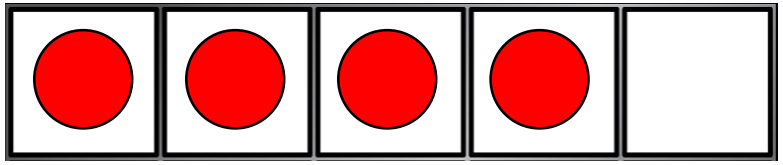

4

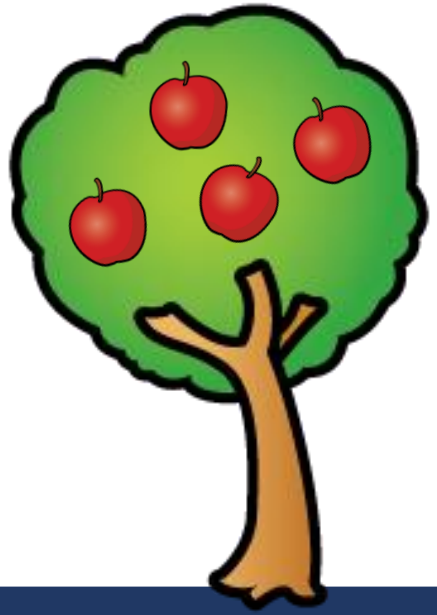

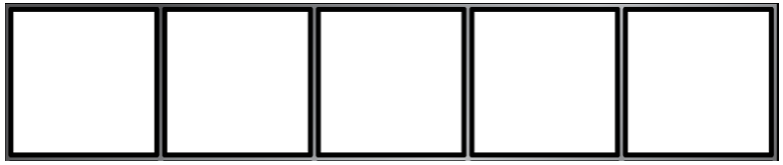

0

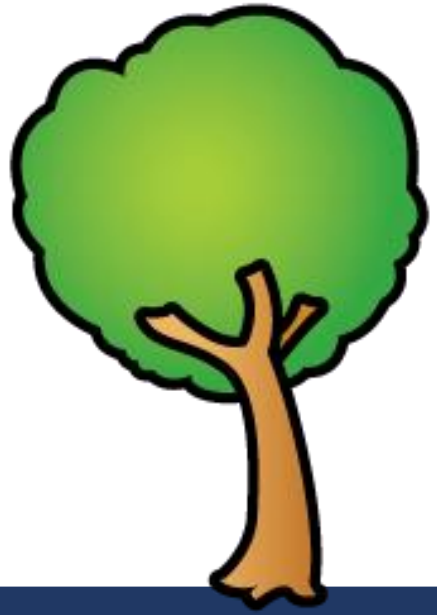

White Rose Maths

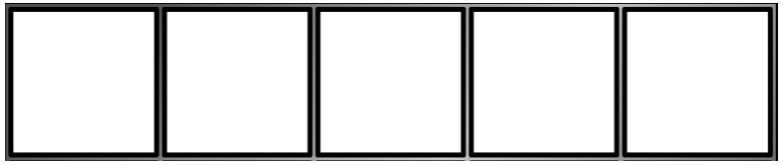

0

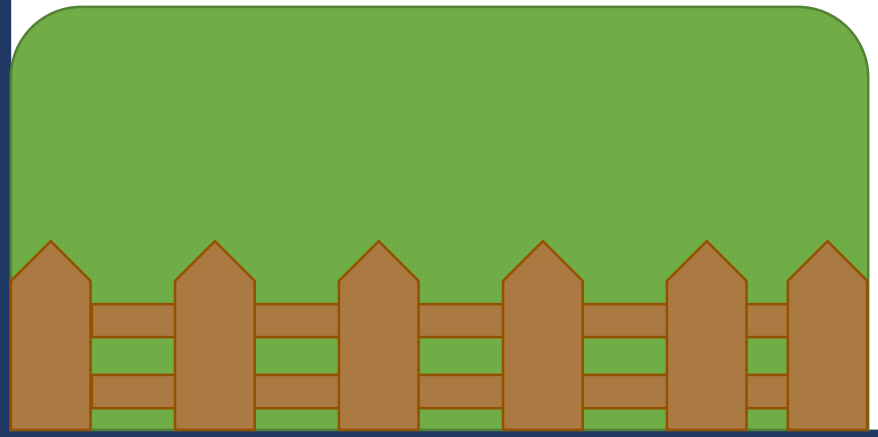

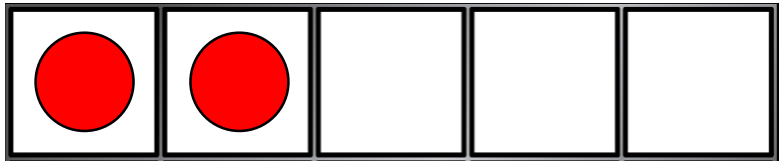

2

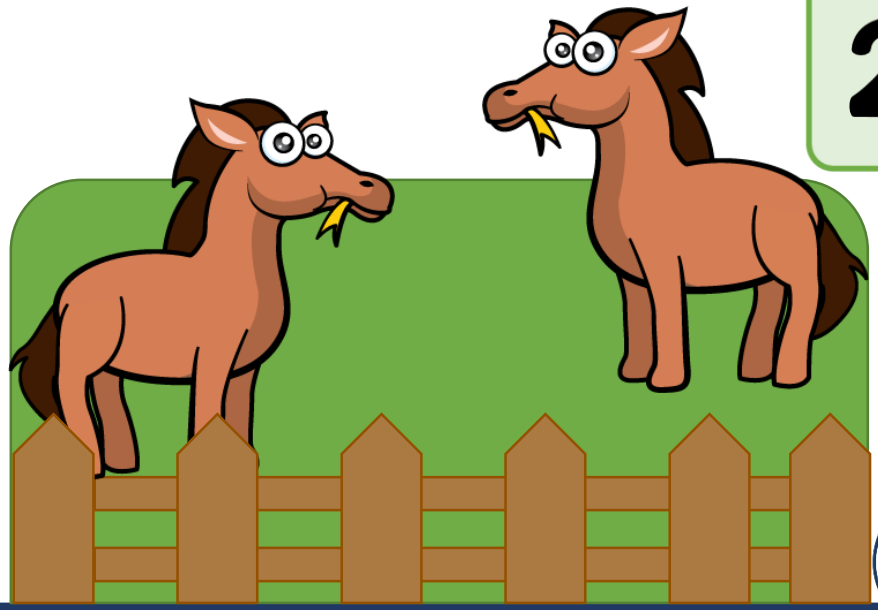

White Rose Maths

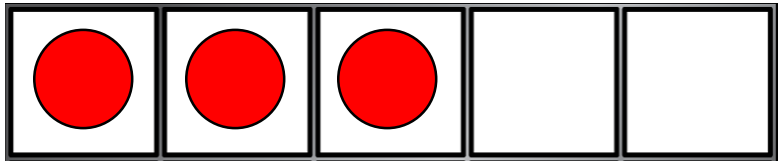

3

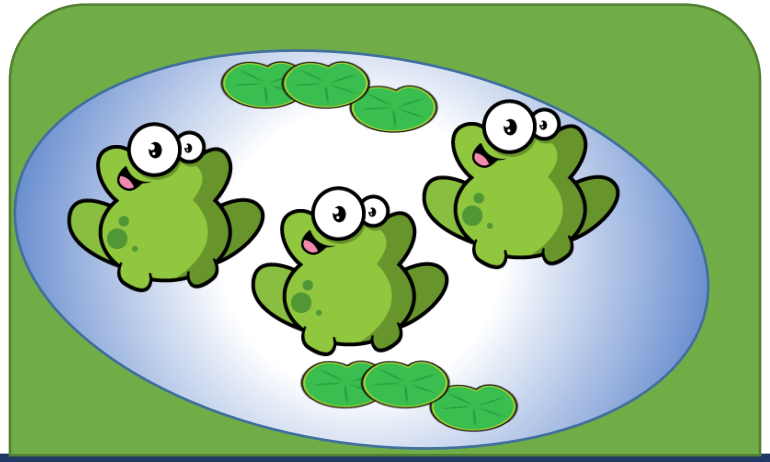

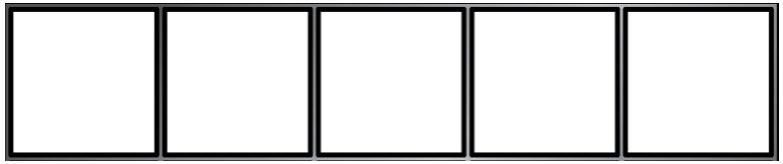

0

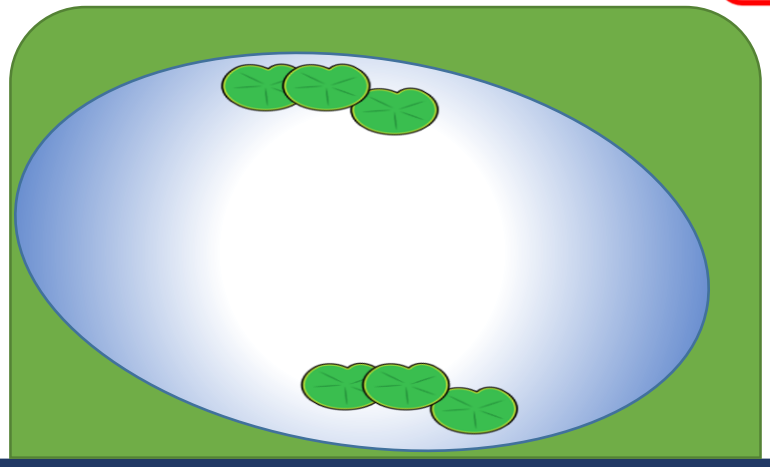

White Rose Maths

#MathsEveryoneCan

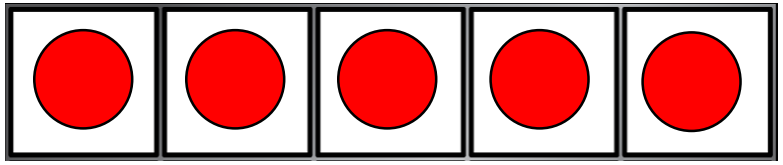

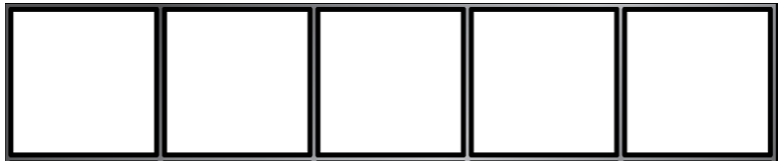

5

0

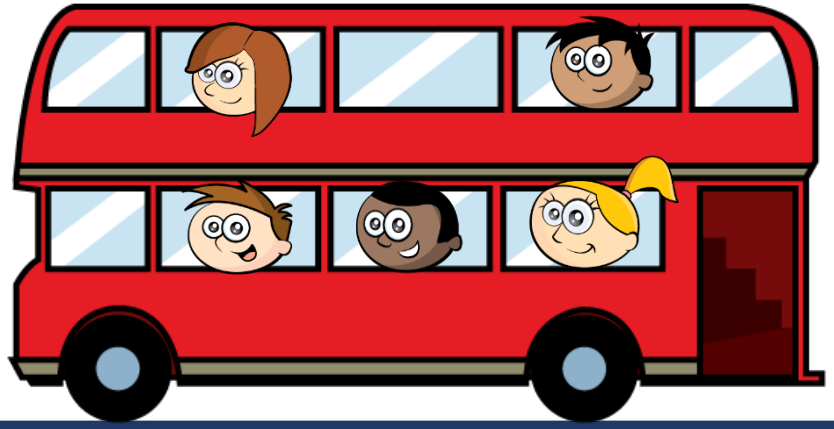

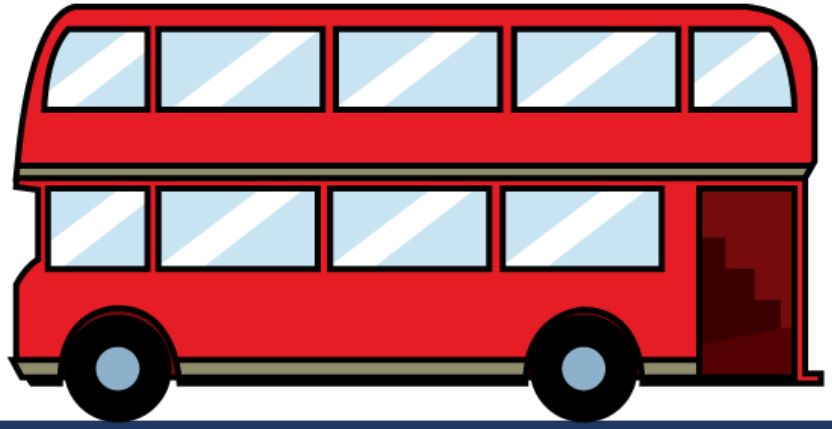

White Rose Maths

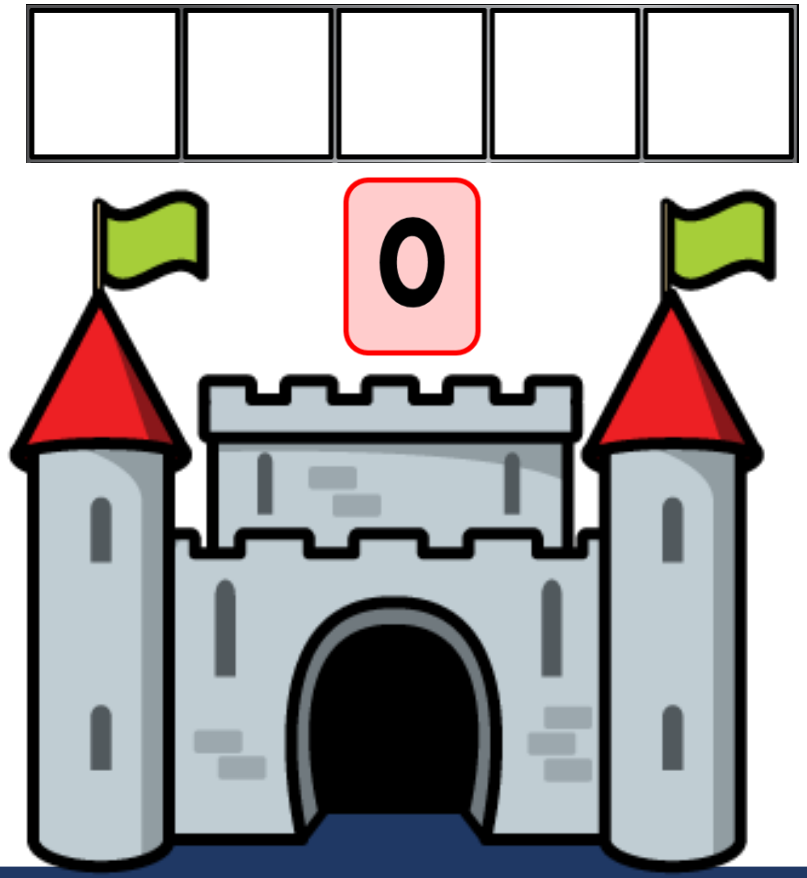

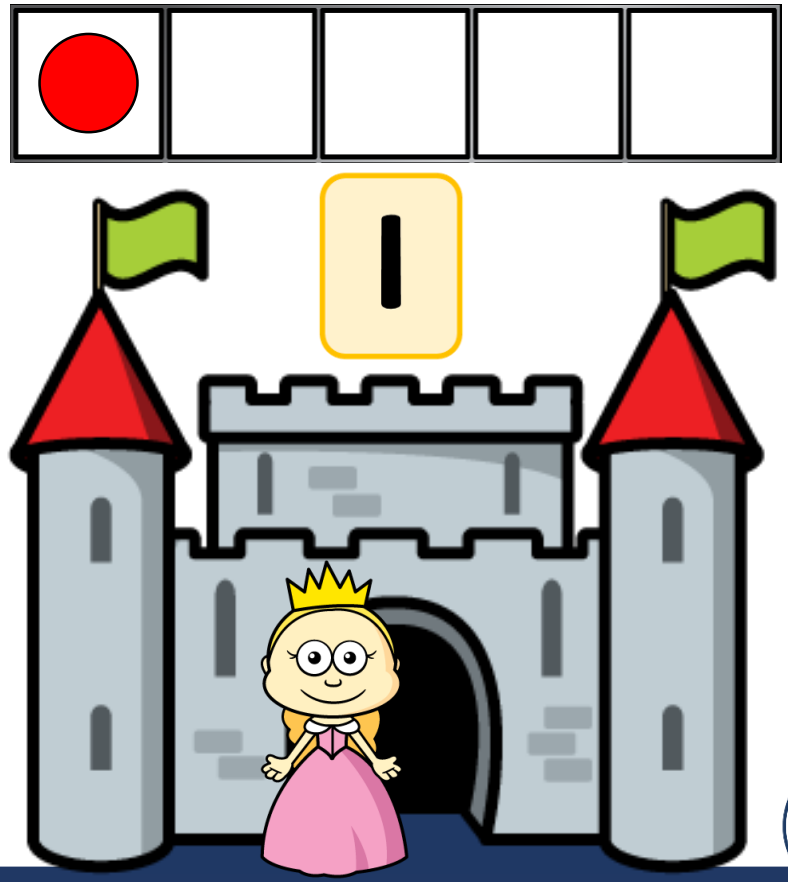

White Rose Maths

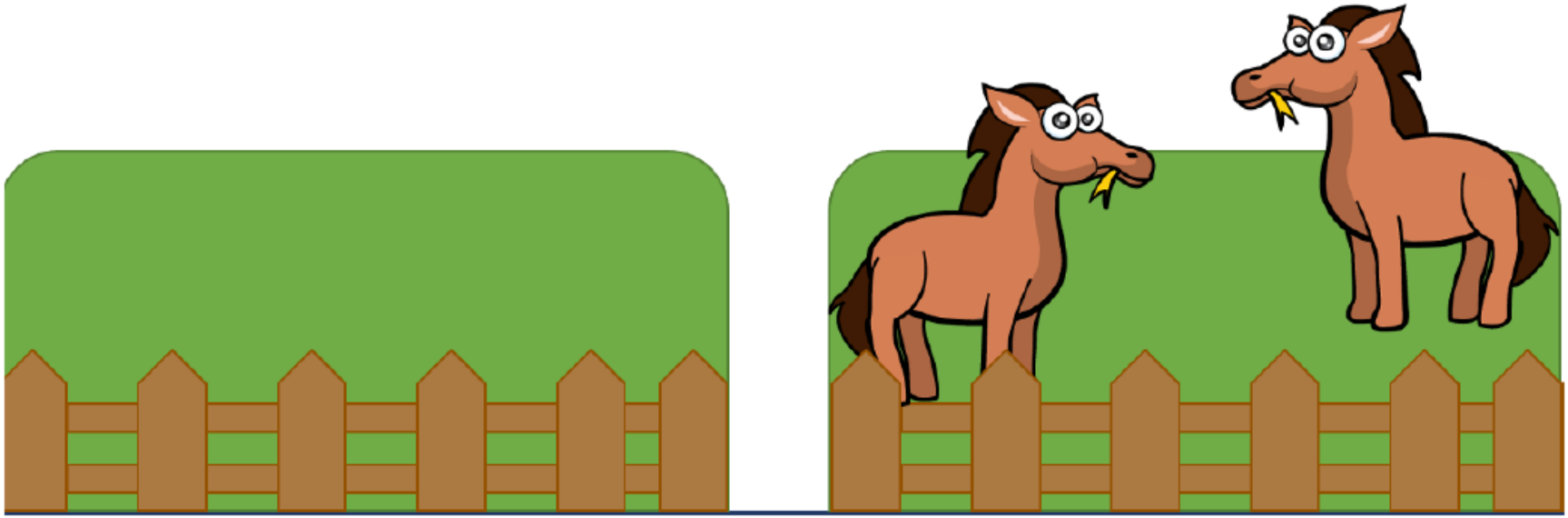

Can you draw some pictures to represent the numbers to 5

How would you represent 0?

You could even go on a walk and look to see where you can spot zero.

You might spot 0 cars on the road or 0 horses in the field.

How many 0s can you find?

White Rose Maths