Name Date

ADDITION SENTENCES TO 12 SHEET 3

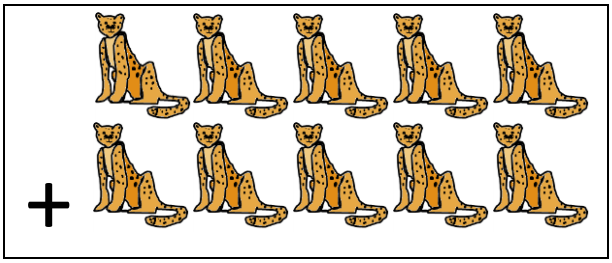

Draw lines to match the addition picture to the sum and answer.

3+5

=8

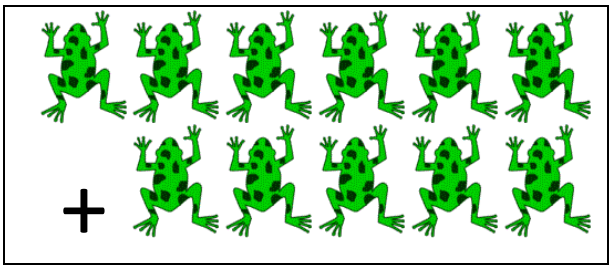

5+5

=9

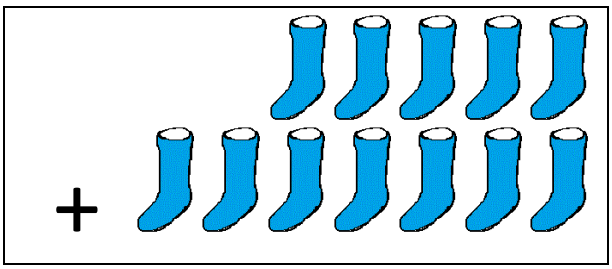

6+5

=10

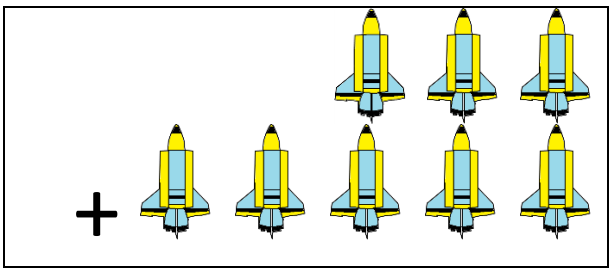

5+4

=11

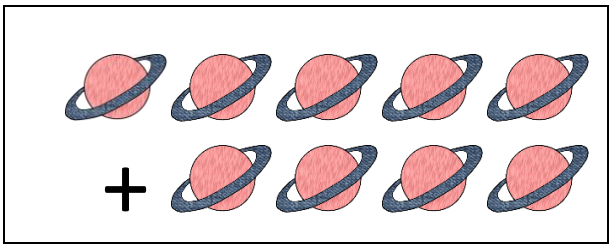

5+7

=12

Free Math sheets, Math games and Math help
MATH-SALAMANDERS.COM

Name Date

ADDITION SENTENCES TO 12 SHEET 3 ANSWERS

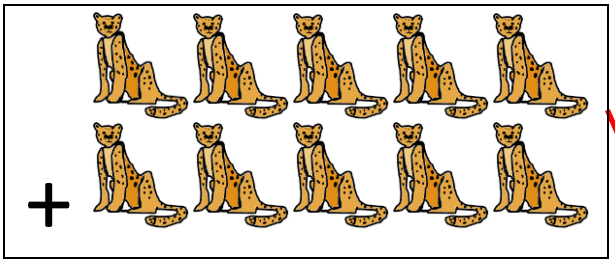

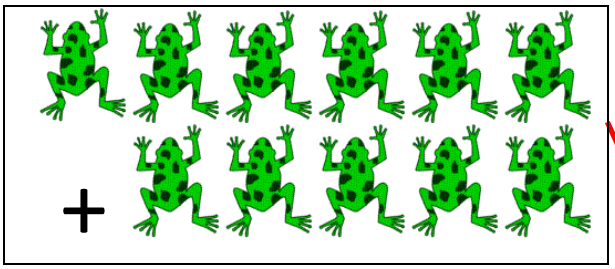

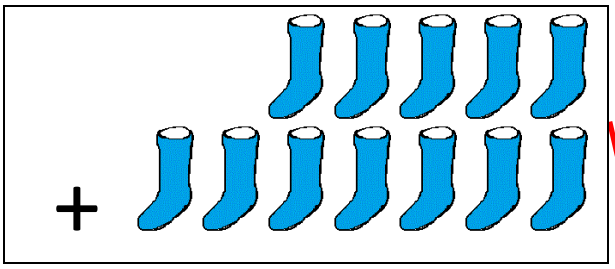

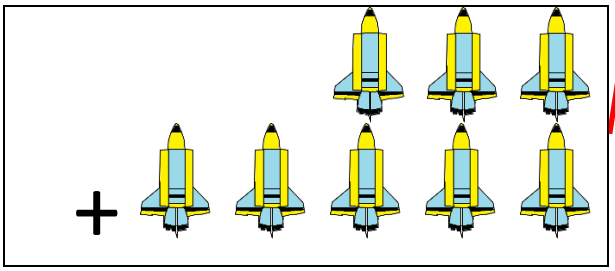

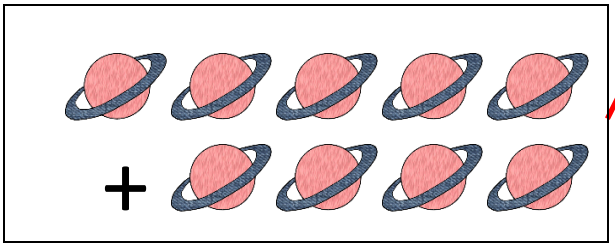

3+5	=8
5+5	=9
6+5	=10
5+4	=11
5+7	=12