Tuesday - Activities

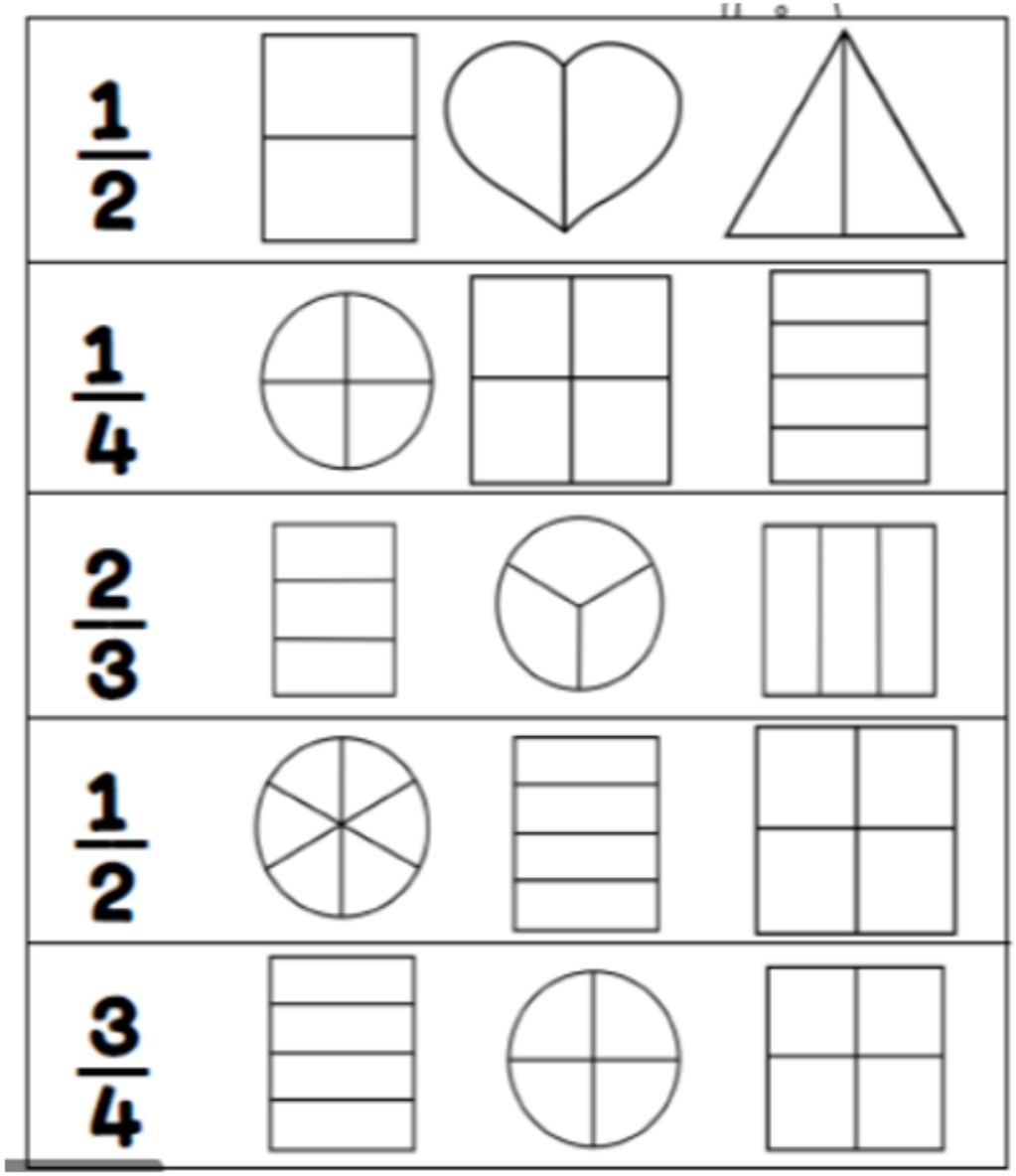

Copy the shapes and colour in the fraction shown on the left.

Use each bar model on the left to complete the additions with fractions on the right.

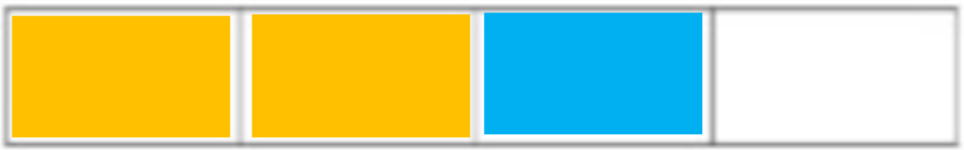

$$\frac{2}{4} + \frac{1}{4} =$$

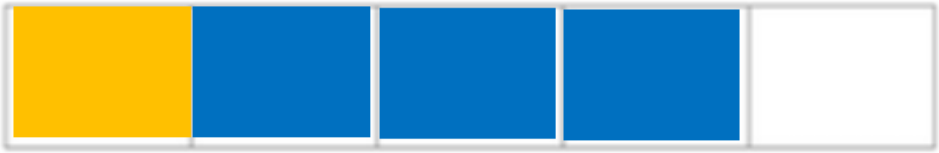

$$\frac{1}{5} + \frac{3}{5} =$$

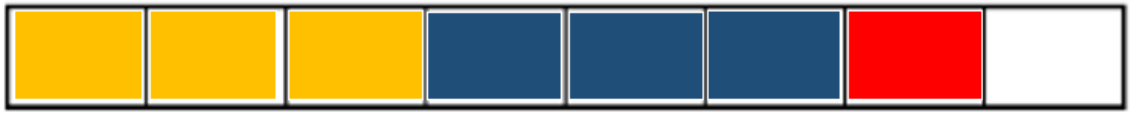

$$\frac{3}{8} + \frac{3}{8} + \frac{1}{8} =$$

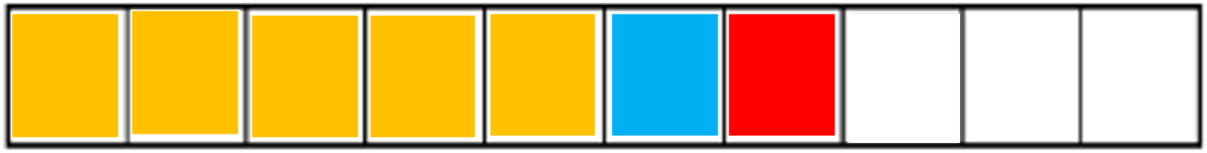

$$\frac{5}{10} + \frac{1}{10} + \frac{1}{10} =$$

Copy and colour in the circles to help you complete the additions with fractions below.

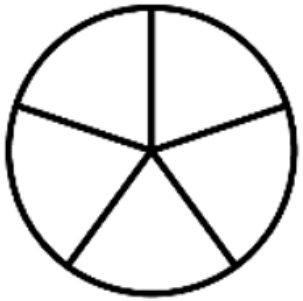

$$\frac{2}{5} + \frac{1}{5} =$$

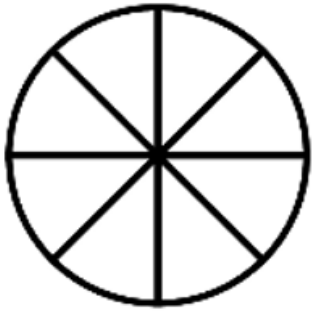

$$\frac{3}{8} + \frac{2}{8} =$$

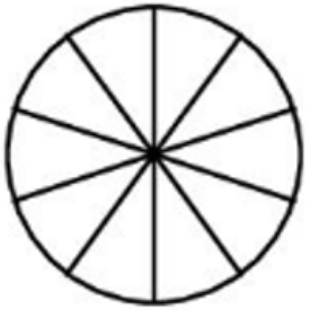

$$\frac{8}{10} + \frac{1}{10} =$$

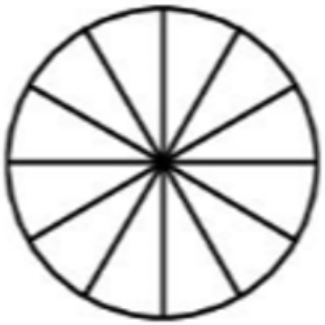

$$\frac{5}{12} + \frac{2}{12} + \frac{4}{12} =$$

Now try these additions with fractions.

$$\frac{1}{11} + \frac{8}{11} =$$

$$\frac{4}{6} + \frac{3}{6} =$$

$$\frac{5}{16} + \frac{2}{16} + \frac{6}{16} =$$

Tuesday - Answers

Use each bar model on the left to complete the additions with fractions on the right.

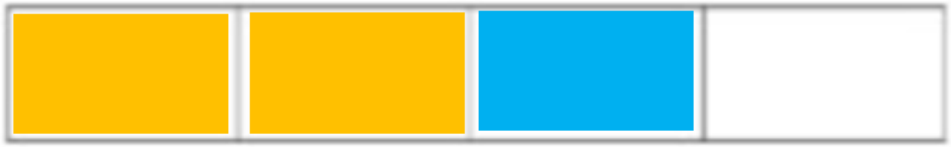

$$\frac{2}{4} + \frac{1}{4} = \frac{3}{4}$$

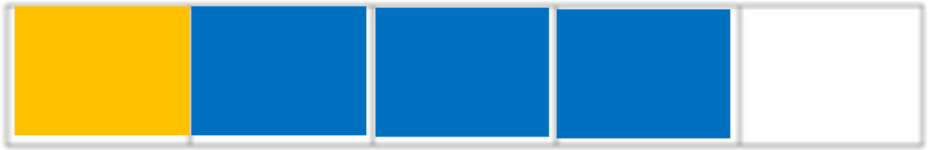

$$\frac{1}{5} + \frac{3}{5} = \frac{4}{5}$$

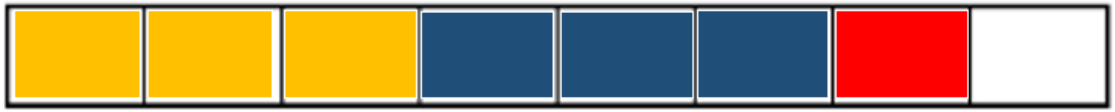

$$\frac{3}{8} + \frac{3}{8} + \frac{1}{8} = \frac{7}{8}$$

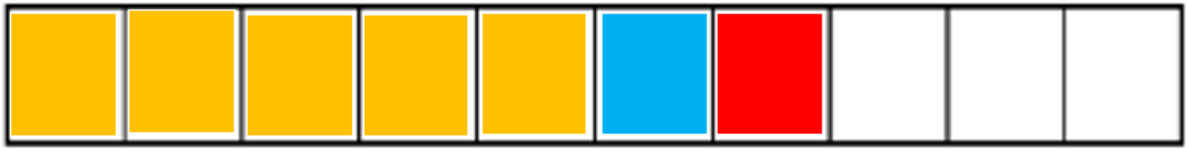

$$\frac{5}{10} + \frac{1}{10} + \frac{1}{10} = \frac{7}{10}$$

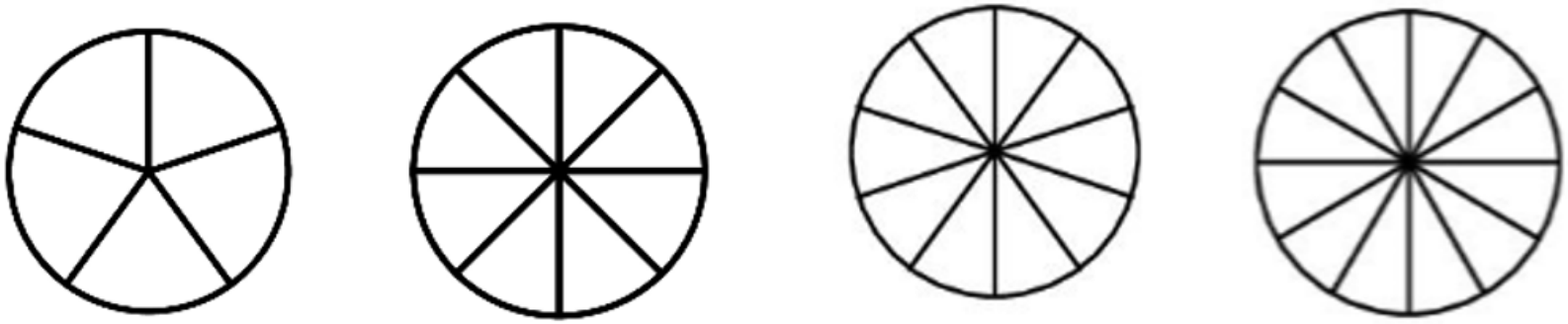

Copy and colour in the circles to help you complete the additions with fractions below.

$\frac{2}{5} + \frac{1}{5} = \frac{3}{5}$ $\frac{3}{8} + \frac{2}{8} = \frac{5}{8}$ $\frac{8}{10} + \frac{1}{10} = \frac{9}{10}$ $\frac{5}{12} + \frac{2}{12} + \frac{4}{12} = \frac{11}{12}$

Now try these additions with fractions.

$\frac{1}{11} + \frac{8}{11} = \frac{9}{11}$ $\frac{4}{6} + \frac{3}{6} = 1\frac{1}{6}$ or $\frac{7}{6}$ $\frac{5}{16} + \frac{2}{16} + \frac{6}{16} = \frac{13}{16}$