Adding two 2 digit numbers—Wednesday 24th February

Please print these pages and complete your work by hand. Then take a photo or scan your finished work and email your work to Miss Brophy.

Add Two 2-Digit Numbers (1)

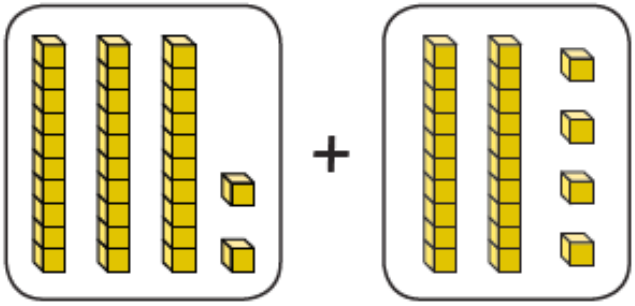

Find the sum of each pair of two-digit numbers.

_____

5 tens and 4 ones + 4 tens and 3 ones = _____

71 + 23	7 tens + 2 tens = _____ 1 one + 3 ones = _____	_____ tens + _____ ones = _____

	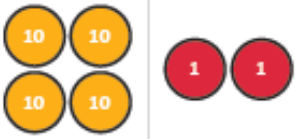	
+	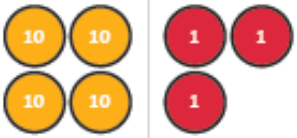	

	6	4
+	2	1

Mr Jones has 32 whiteboard pens and 17 rulers.
How many items does he have in total?

twinkl.com

Add Two 2-Digit Numbers (1)

Asma calculates the answer to this addition.

45 + 32

She works it out like this:

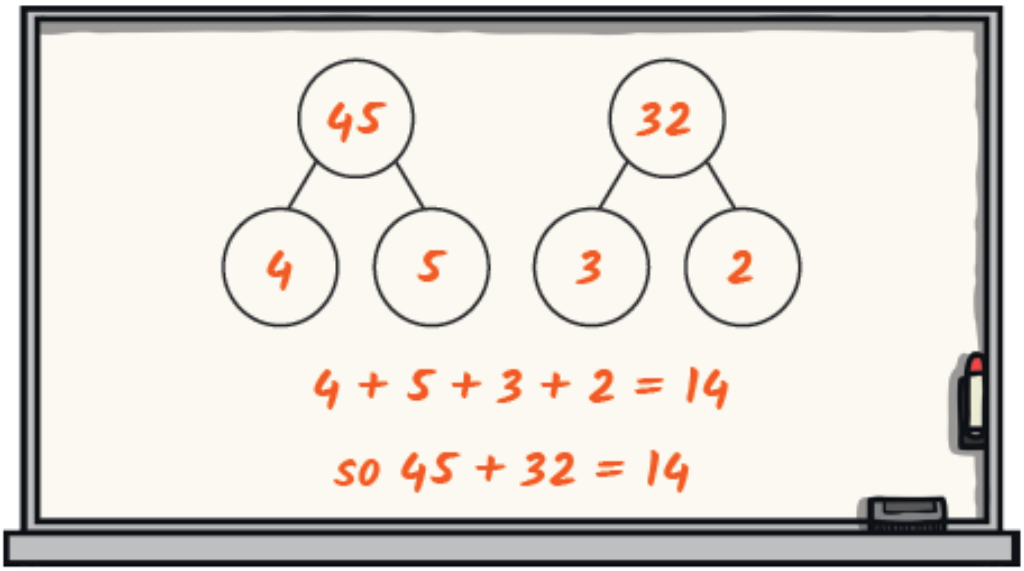

Do you agree with her answer? Explain why.

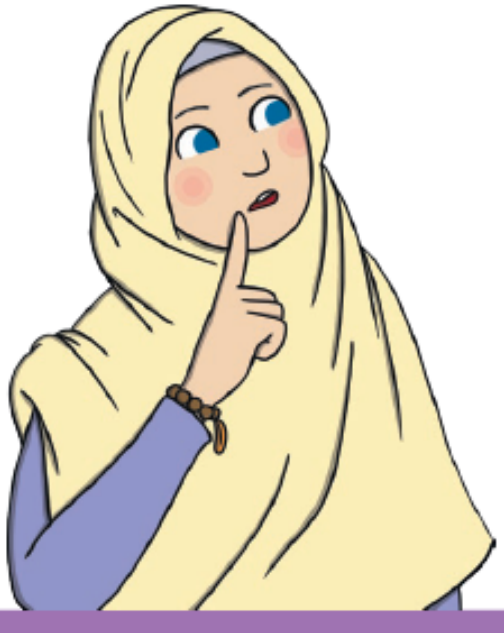

Show Asma how to find the correct answer using a part-whole model.

Then, show Asma how she could have checked her answer using a different method.

twinkl.com

Add Two 2-Digit Numbers (1)

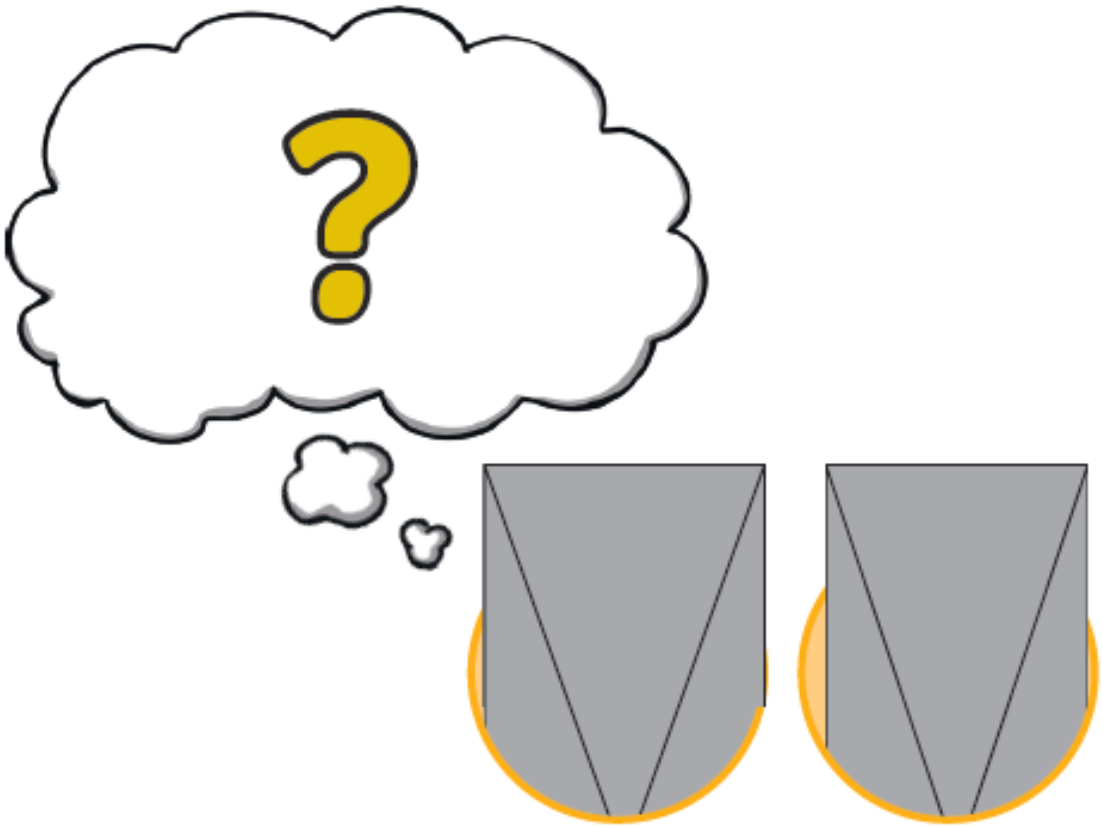

Choose two of these numbers to add together.

12	45	51	34

How many different totals can you make?

What is the greatest number you can make?

What is the smallest number you can make?

twinkl.com