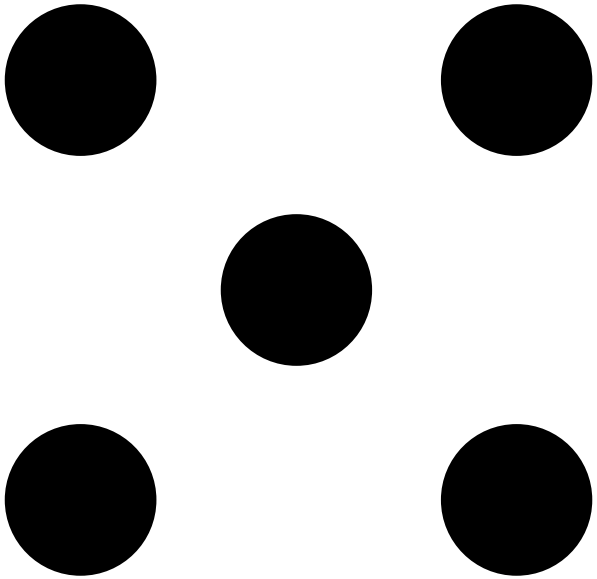

White Rose Maths

#MathsEveryoneCan

4

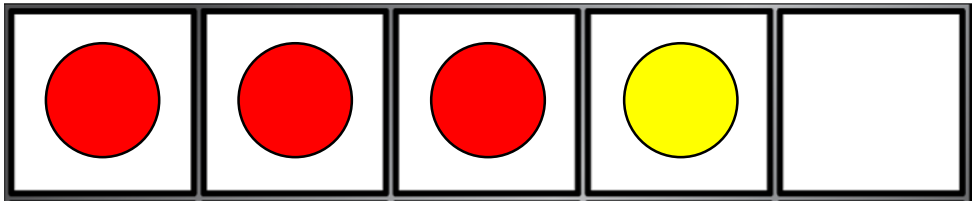

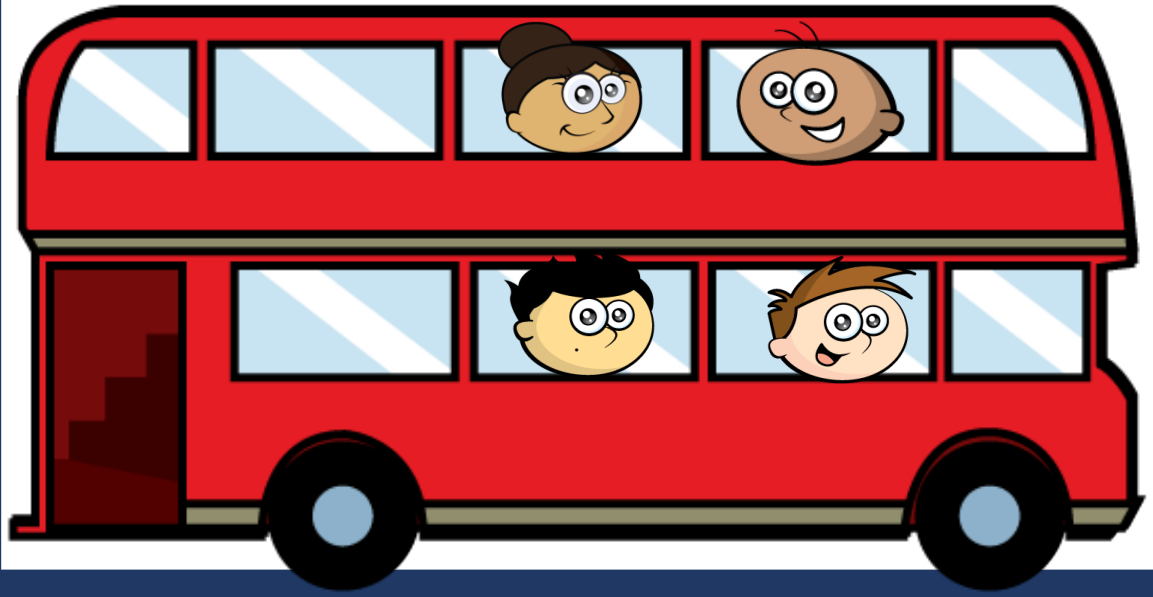

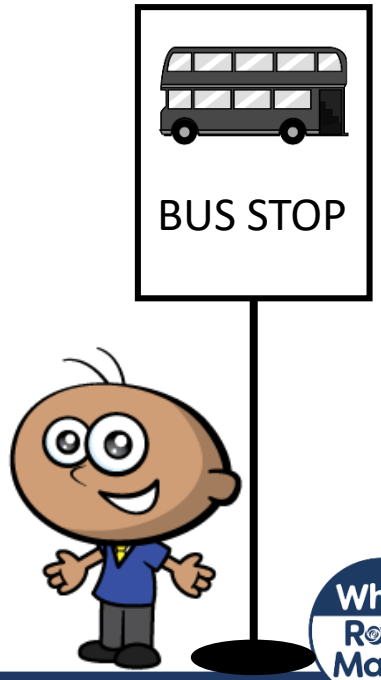

White Rose Maths

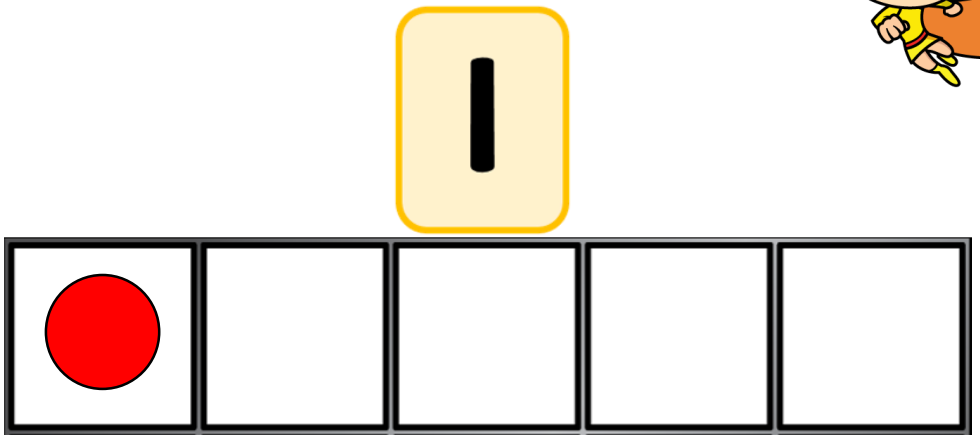

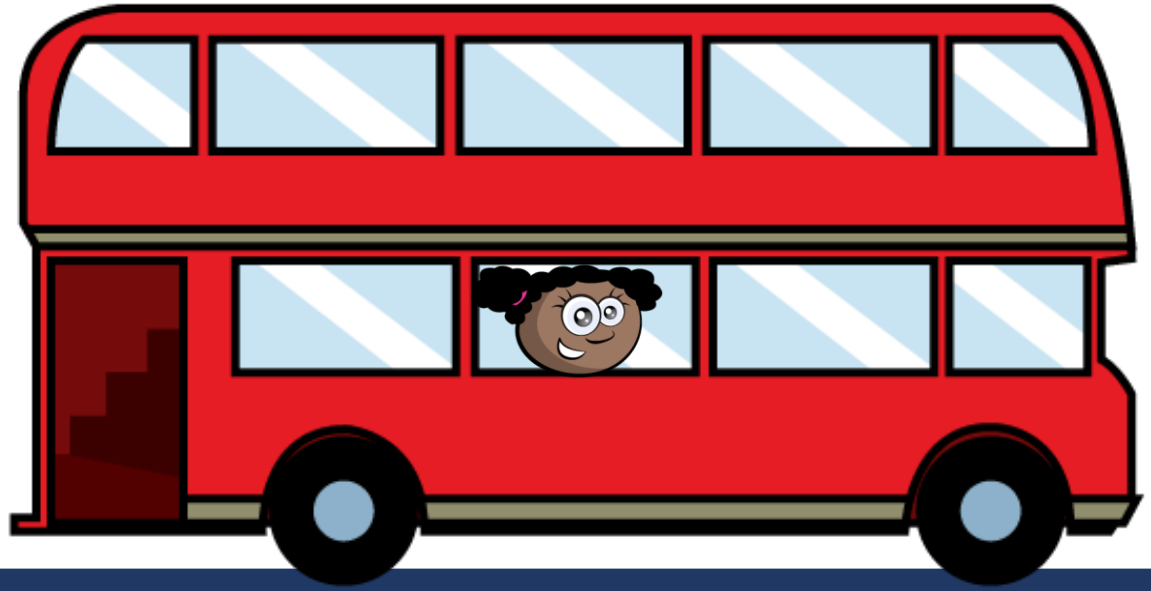

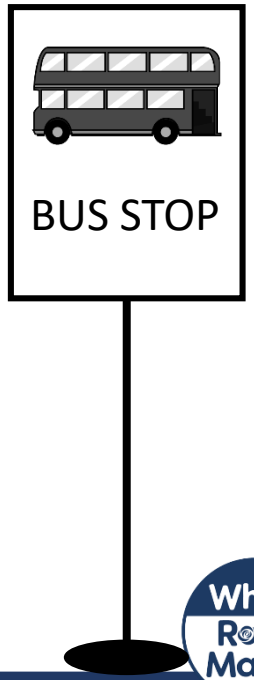

White Rose Maths

3

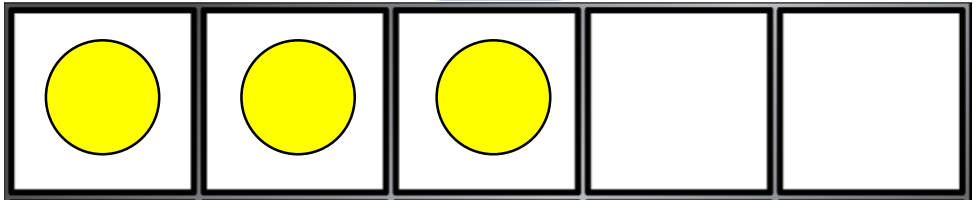

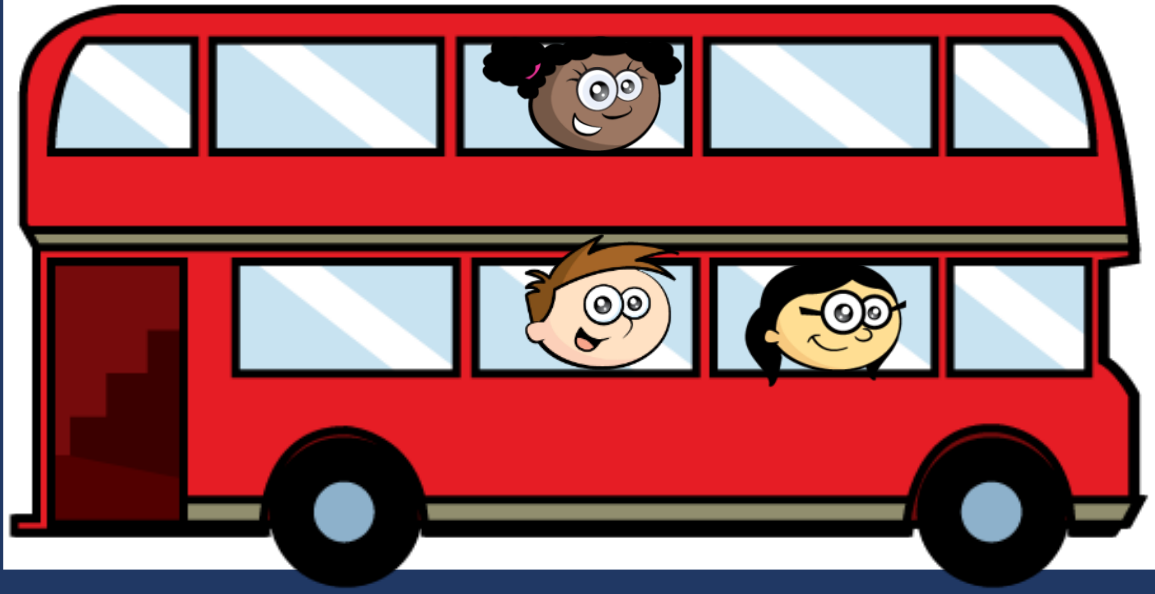

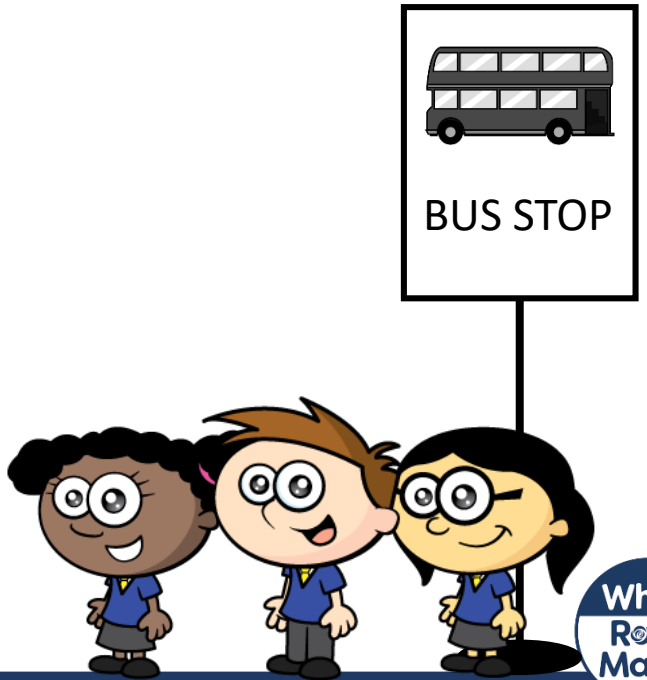

White Rose Maths

5

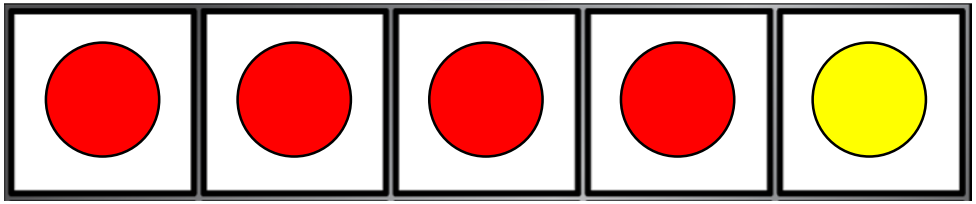

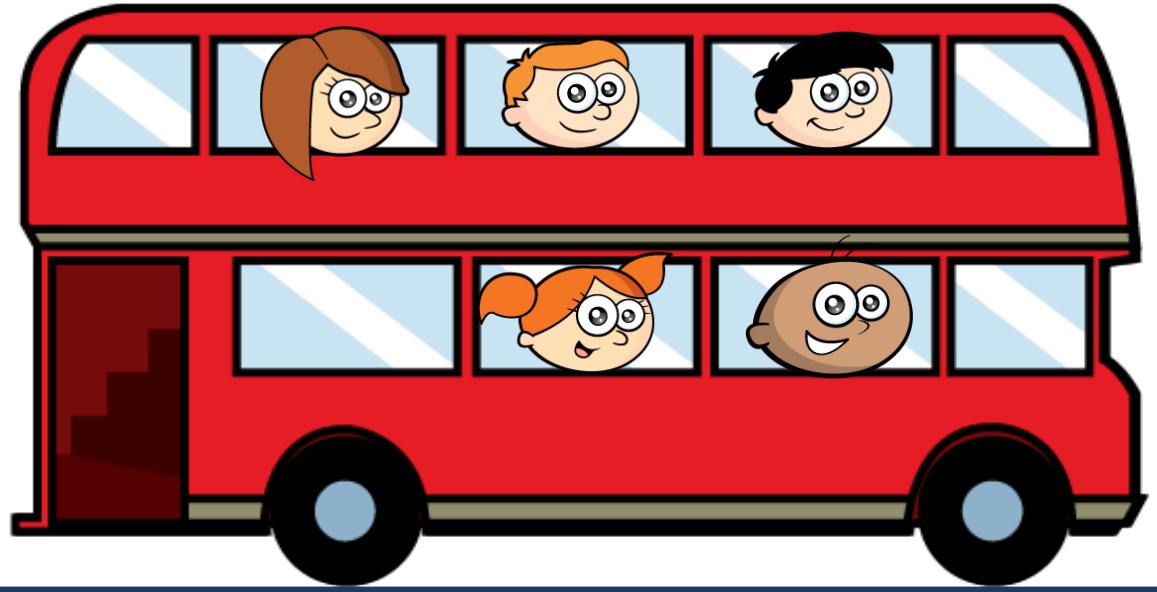

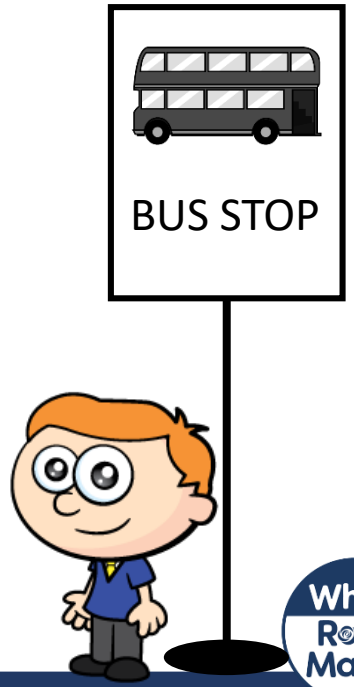

White Rose Maths

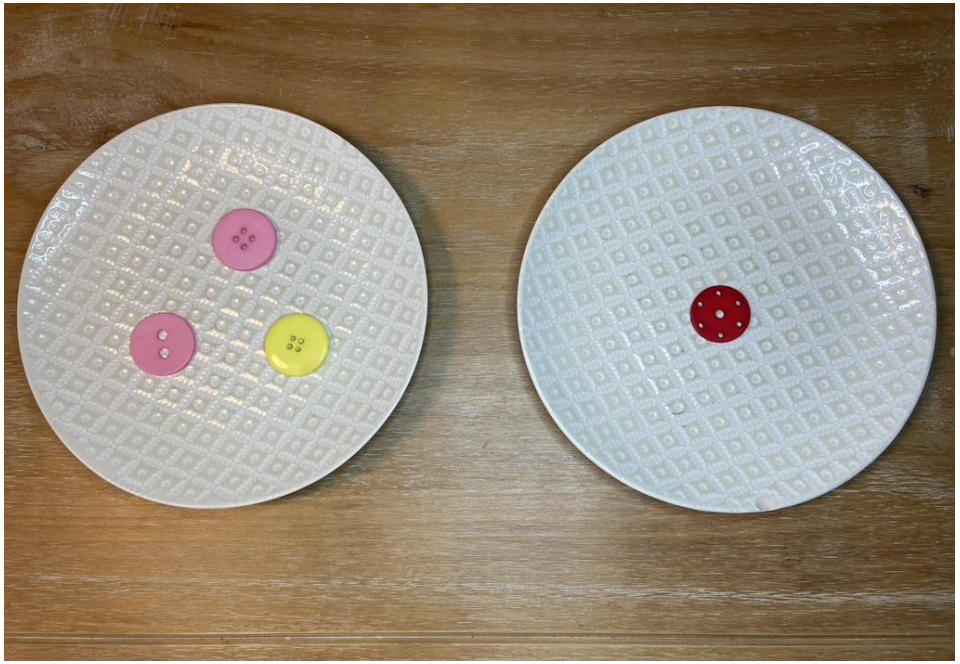

Tuesday

#MathsEveryoneCan

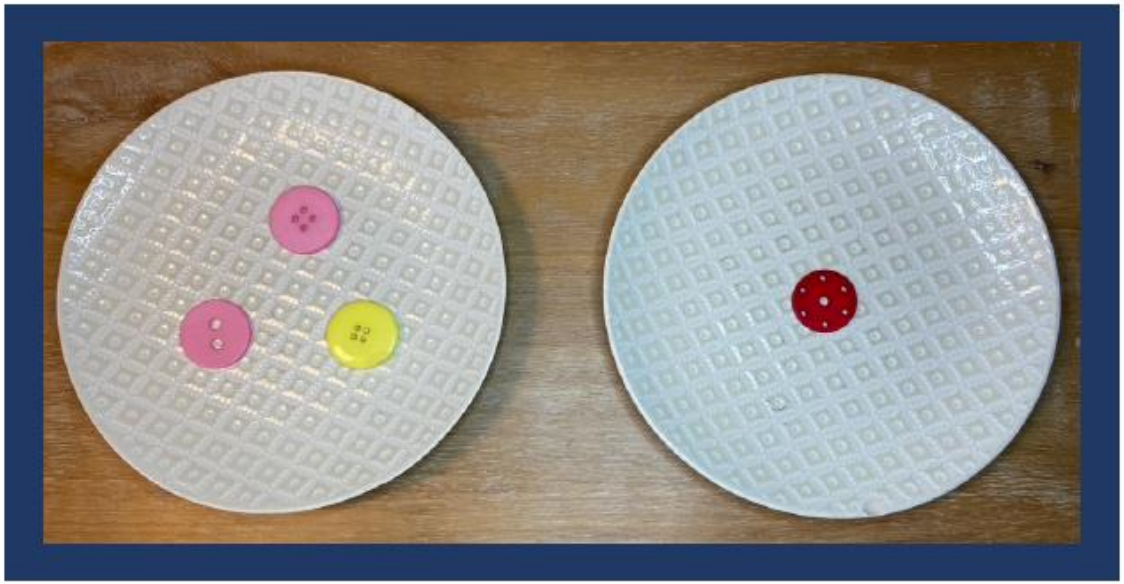

Use 2 plates to explore the composition of numbers to 5

Place some of your buttons on one plate and the rest on another plate.

How many buttons are on each plate?

How many buttons do you have altogether?

What if you used 3 plates?

White Rose Maths